NAME _____ DATE _____

CAMPARING THE NUMBERS

Count the objects and fill in the number bond and place value chart. Complete the sentences to add the tens and ones.

1) 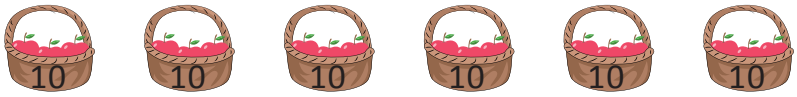

6 x 10 = 60

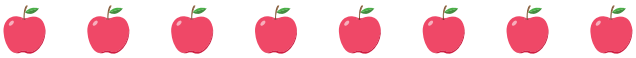

8 x 1 = 8

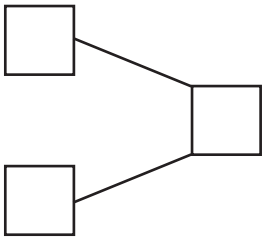

60 + 8 = ____.

How much 68 is more than 60 ? Ans: ____.

---

2) 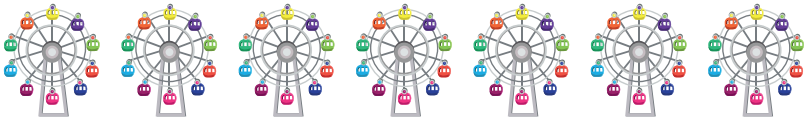

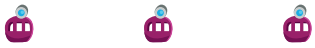

7 x 10 = 70

3 x 1 = 3

Tens	Ones

70 + 3 = ____.

How much 73 is more than 70 ? Ans: ____.

---

3) 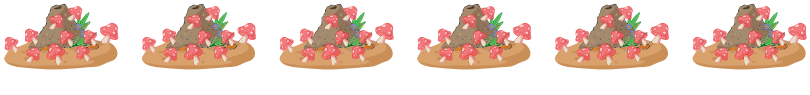

9 x 10 = 90

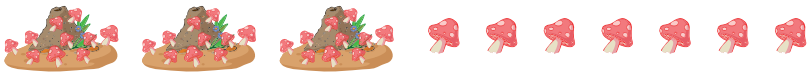

7 x 1 = 7

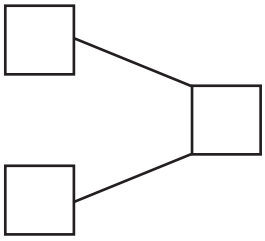

90 + 7 = ____.

How much 97 is more than 90 ? Ans: ____.

---

4) 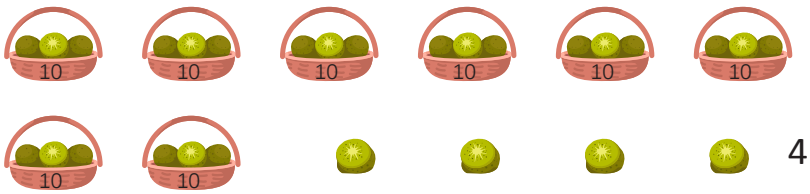

8 x 10 = 80

4 x 1 = 4

Tens	Ones

80 + 4 = ____.

How much 84 is more than 80 ? Ans: ____.

edubuzzkids.com © 2013. All Rights Reserved.